Practice Drill:
Identify all intervals

1.

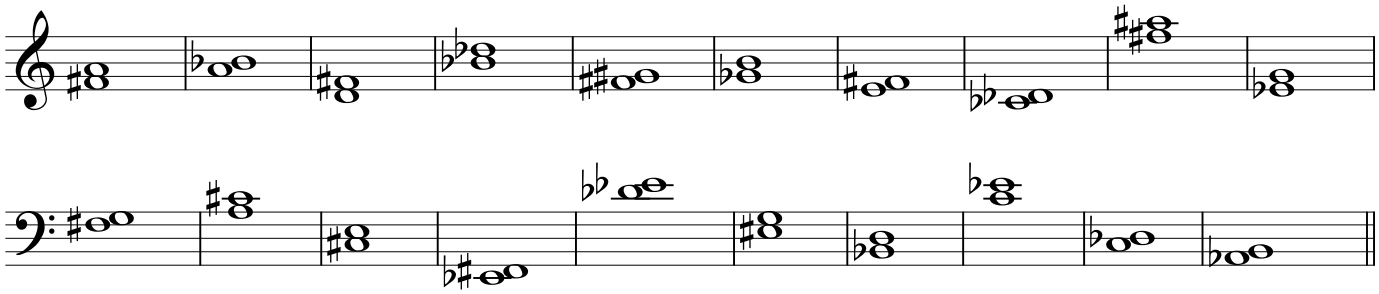

Identify the following 2nds and 3rds by number size and quality:

2.

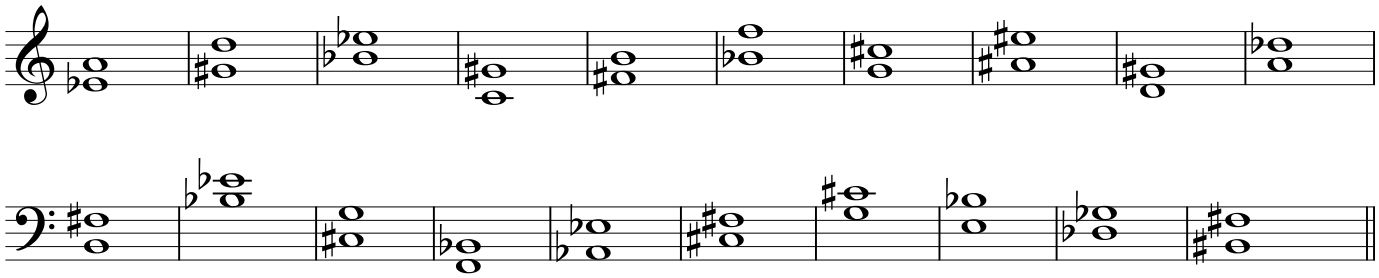

Identify the following 4ths and 5ths by number size and quality:

3.

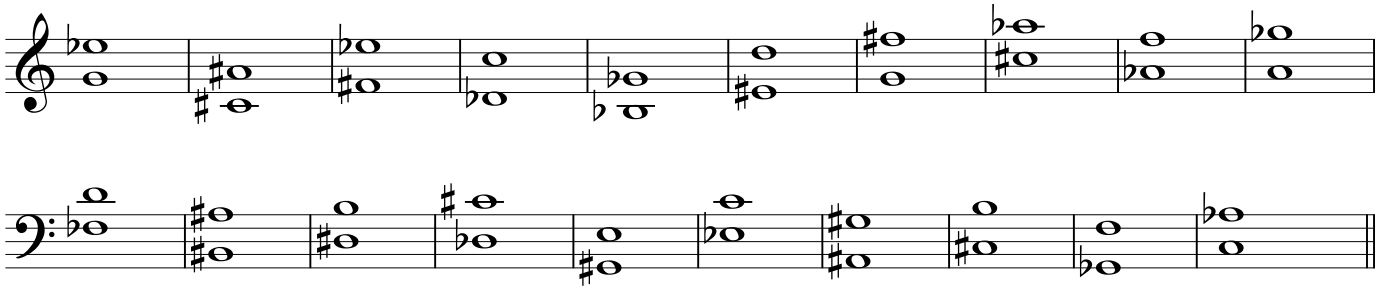

Identify the following 6ths and 7ths by number size and quality:

4.

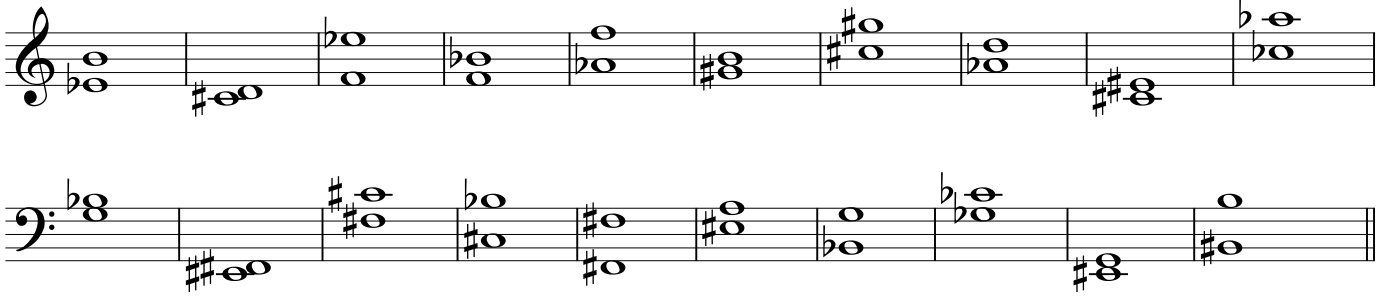

Identify the following mixed intervals by number size and quality:

5.

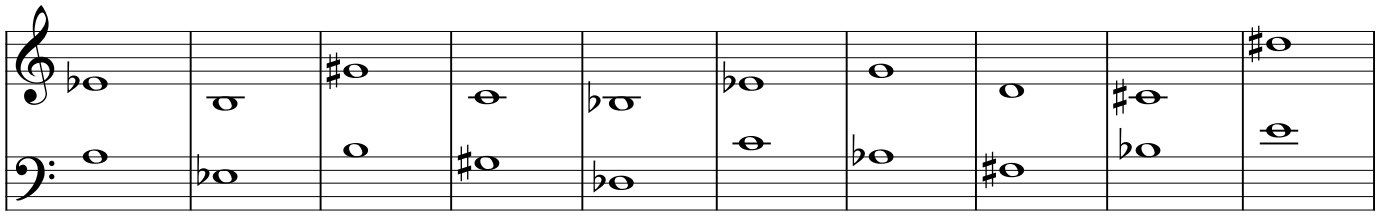

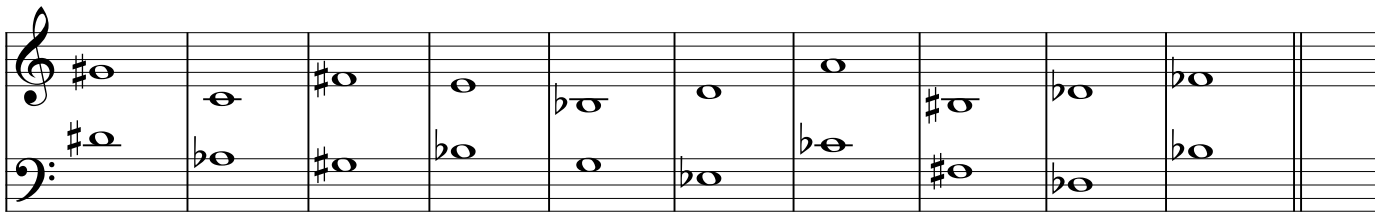

Identify the following mixed intervals by number size and quality:

6.

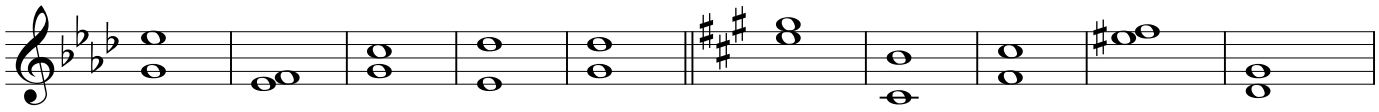

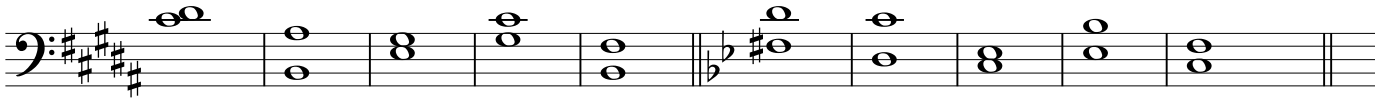

Identify the following intervals. Accidentals in the key signature must be considered when determining the quality of the interval.

7.

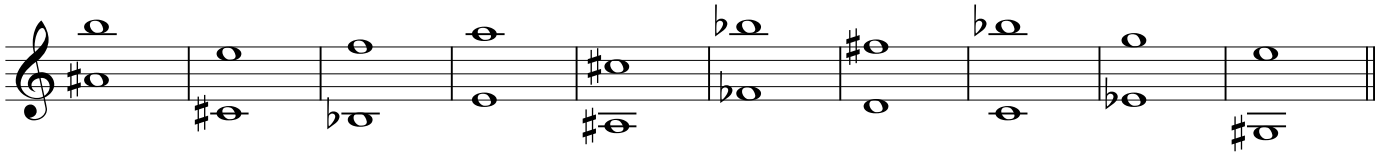

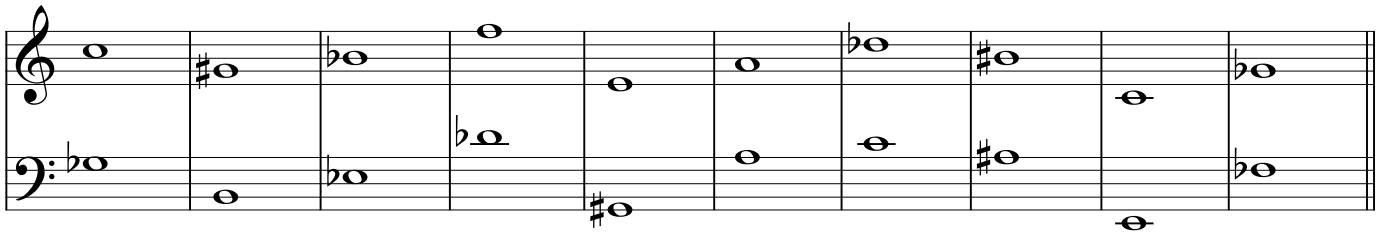

Identify the following compound intervals: