Practice Drill:
Treble and Bass Cefs

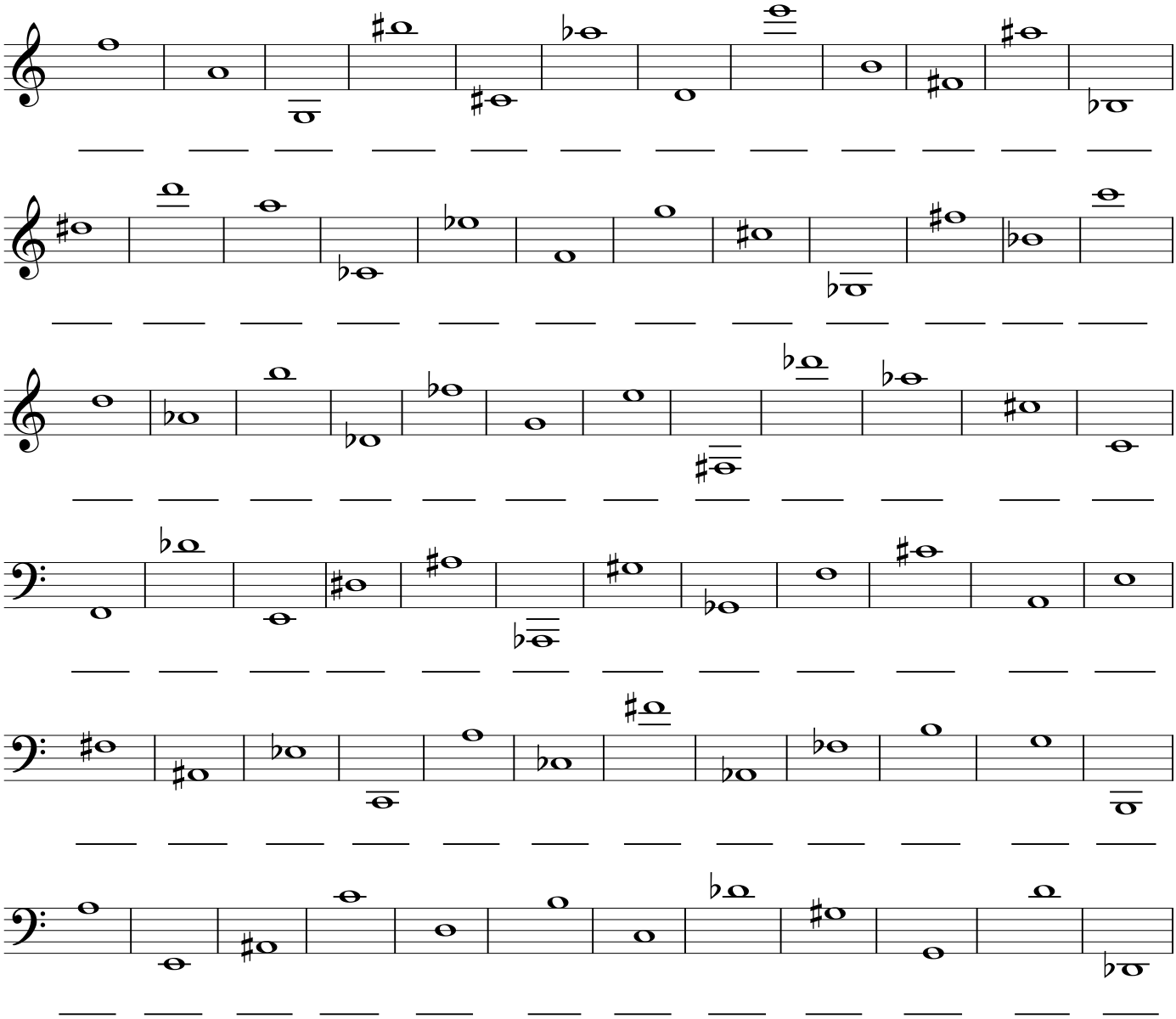

A. Identify the following pitches:

B. Write the following pitches in the alternate clef. The octave must be the same. Label the pitch below each pair.

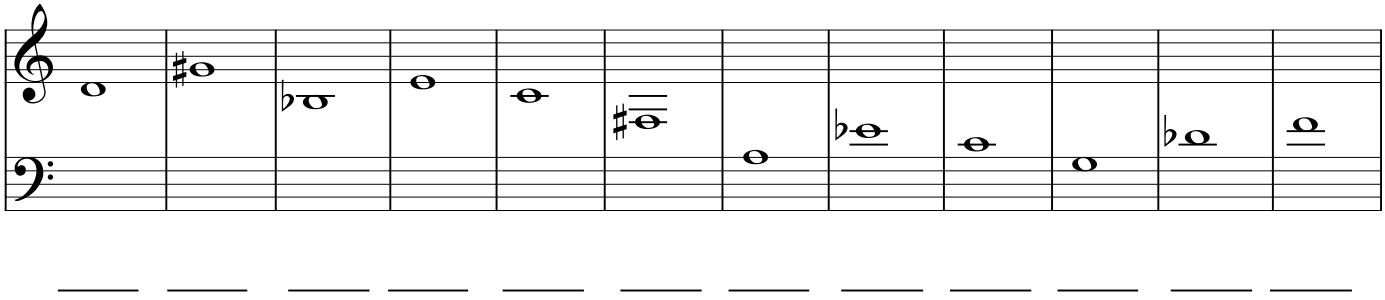

C. Write the **octave** *below* each of the following pitches (place in the bass clef). Label each of the pitch classes.

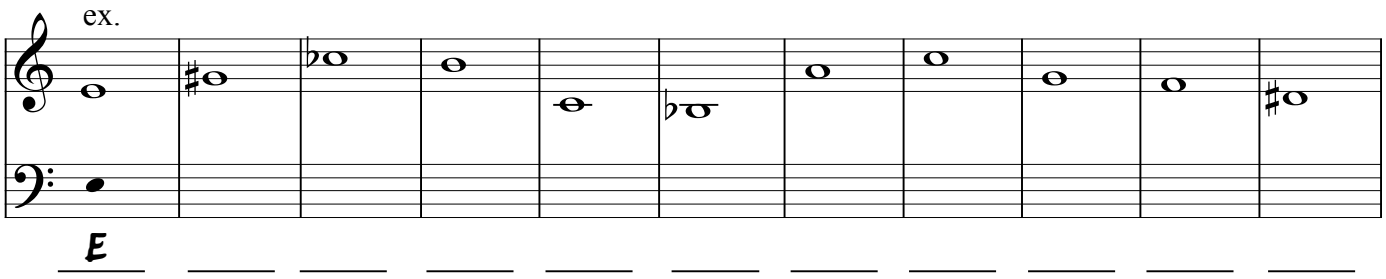

D. Write the **octave** *above* each of the following pitches (place in the treble clef). Label each of the pitch classes.

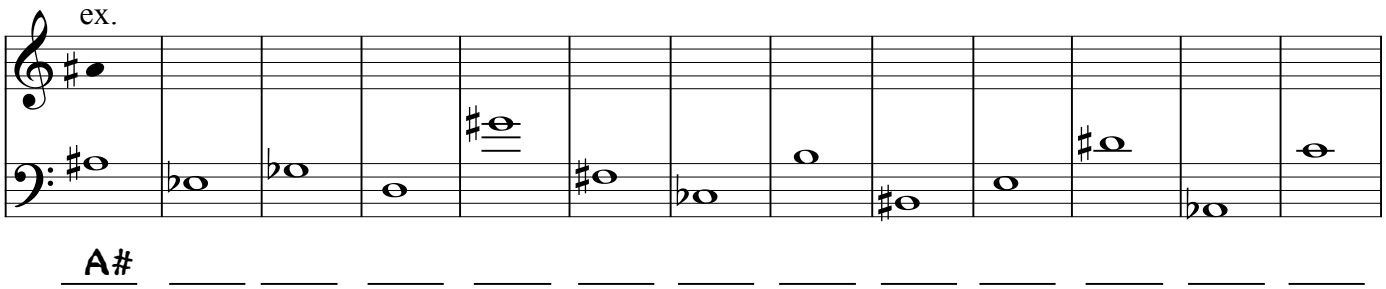

E. Write the following pitches in the treble clef:

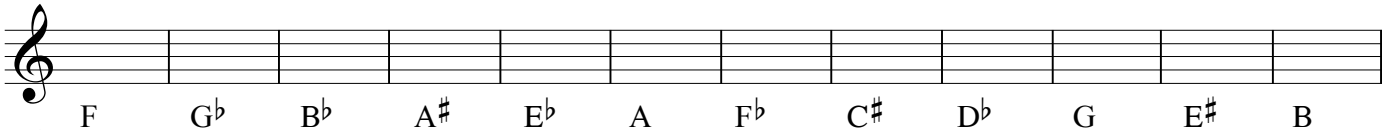

F G♭ B♭ A♯ E♭ A F♭ C♯ D♭ G E♯ B

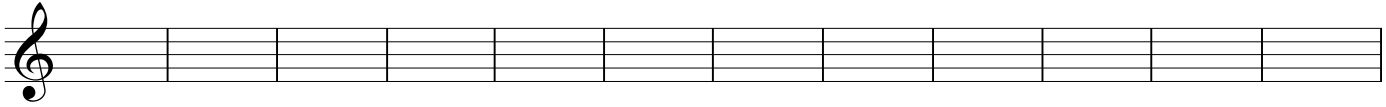

A E♭ D♯ G B♯ middle C F♯ C♯ E♭ A♭ G D

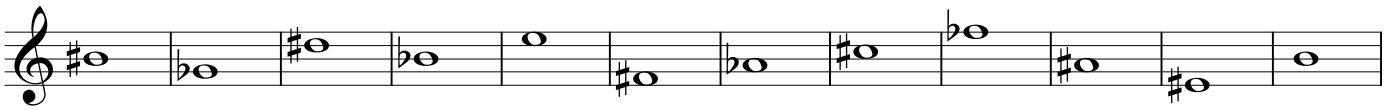

F. Notate an enharmonic equivalent to each of the following pitches:

G. Write the following pitches in the bass clef:

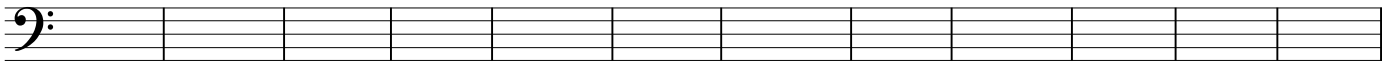

C♯ B E♯ A D G♭ F♭ middle C E A♯ D♭ B♯

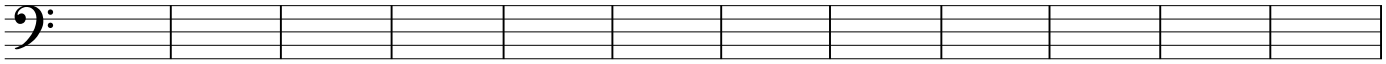

F♭ middle C D♯ F♯ G B A E♯ C♭ G♭ D♭ A♭

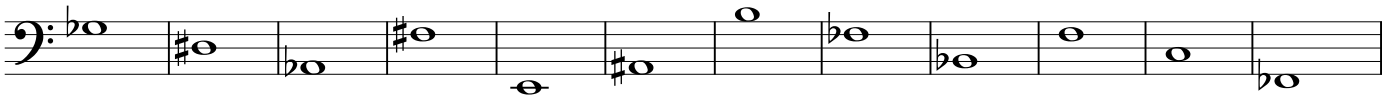

H. Notate an enharmonic equivalent to each of the following pitches: